Draw the quantity of eggs and add them. Write the answer in the square.

3 3

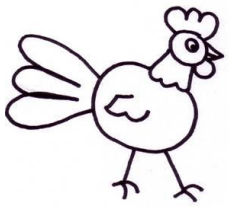

5 2

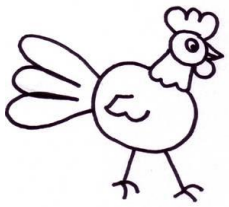

7 1

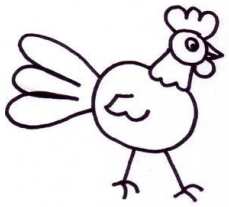

8 2

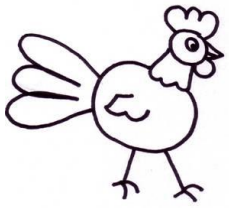